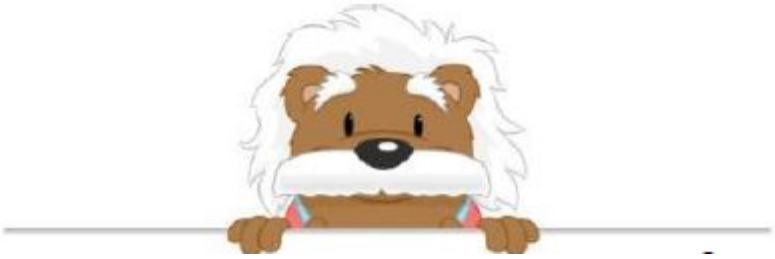

Périmètre du cercle

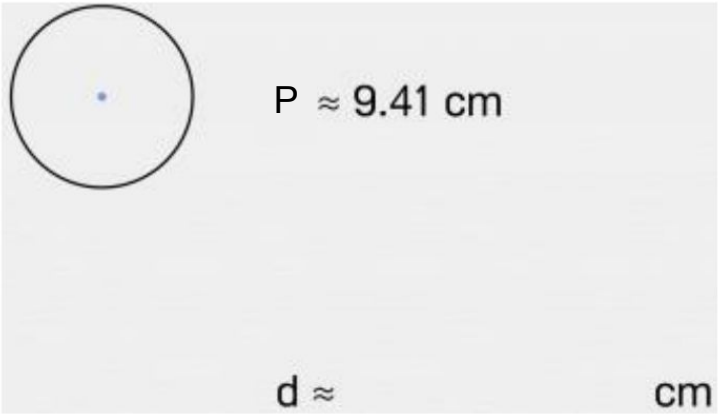

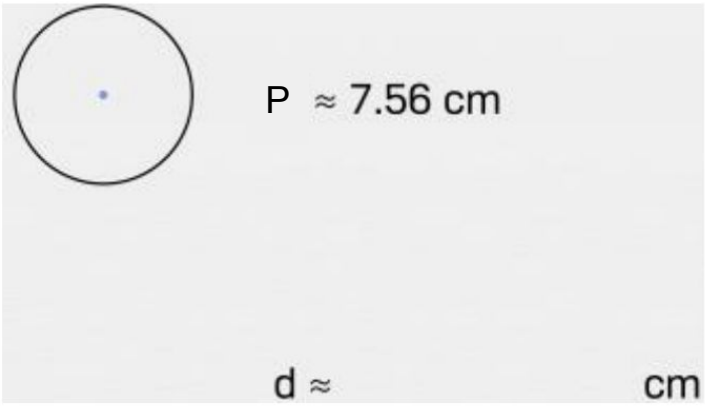

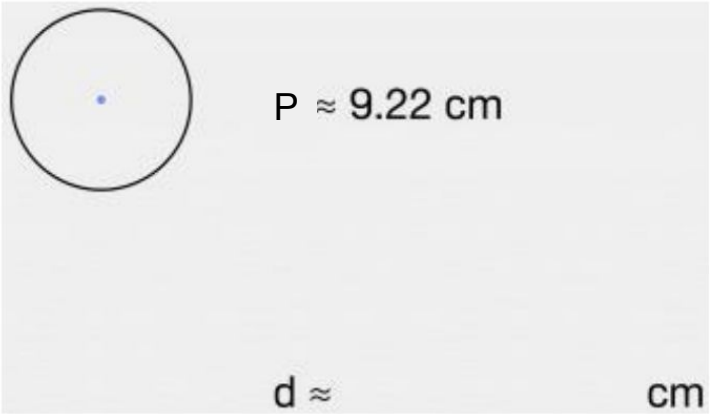

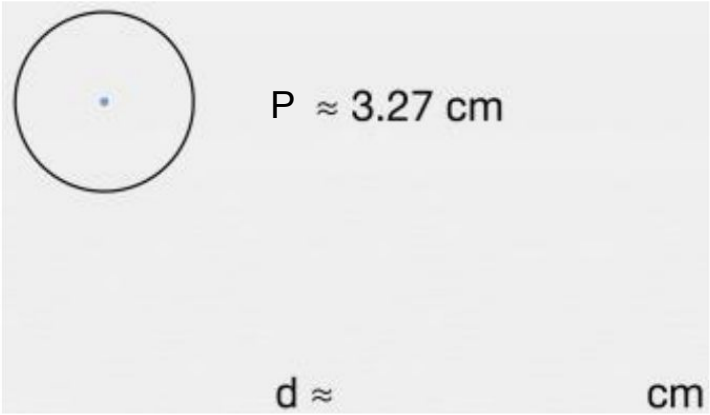

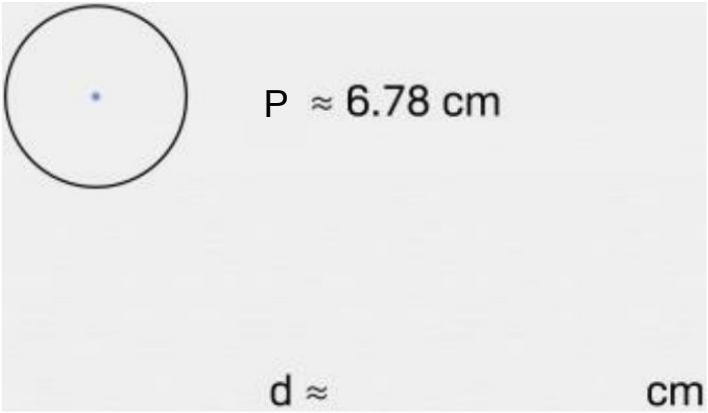

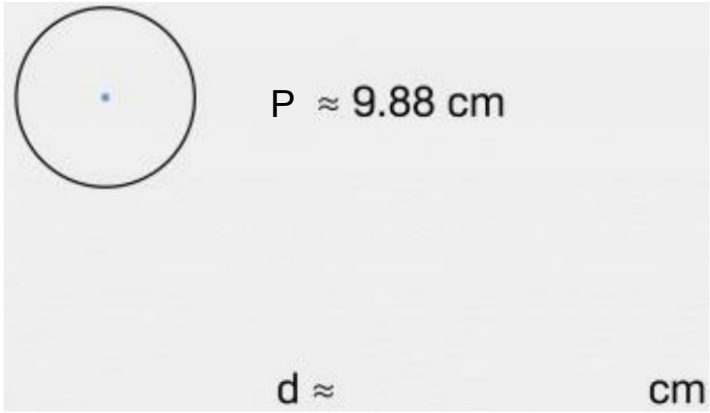

Trouvez les diamètres des cercles en utilisant leurs périmètres