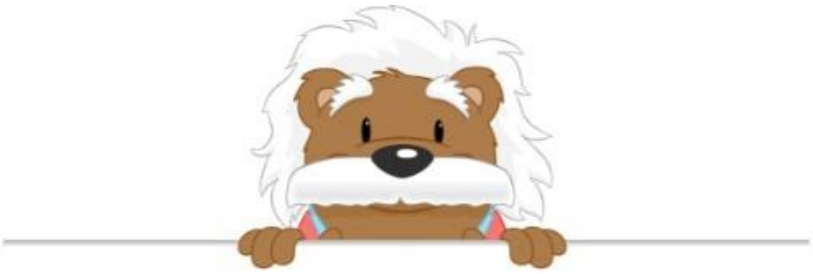

Les symboles en géométrie

Quels côtés sont de même longueur ? Entoure les bonnes étiquettes.

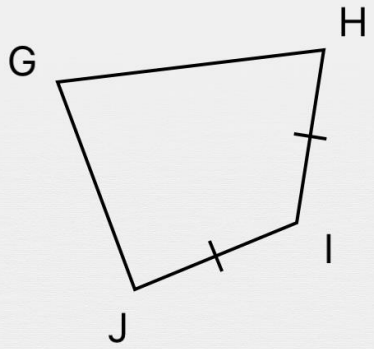

[GH]

[HI]

[IJ]

[JG]

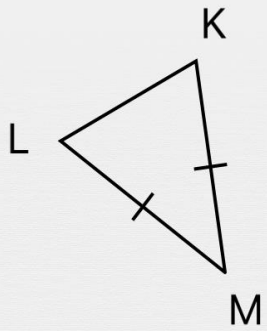

[KM]

[LK]

[ML]

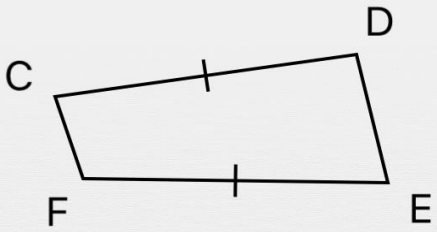

[CD]

[FC]

[EF]

[DE]

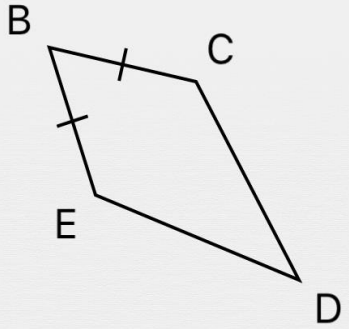

[EB]

[CD]

[BC]

[DE]

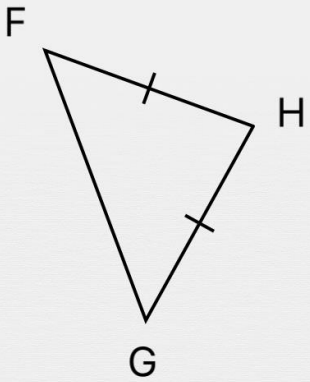

[GF]

[HG]

[FH]

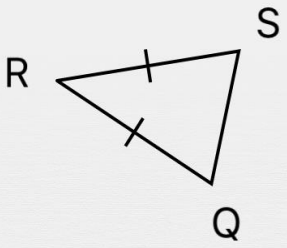

[SQ]

[QR]

[RS]